19 - JEU DE HIP ET RECTANGLES

D'après « Ludi Maths 2 » : APMEP Poitiers

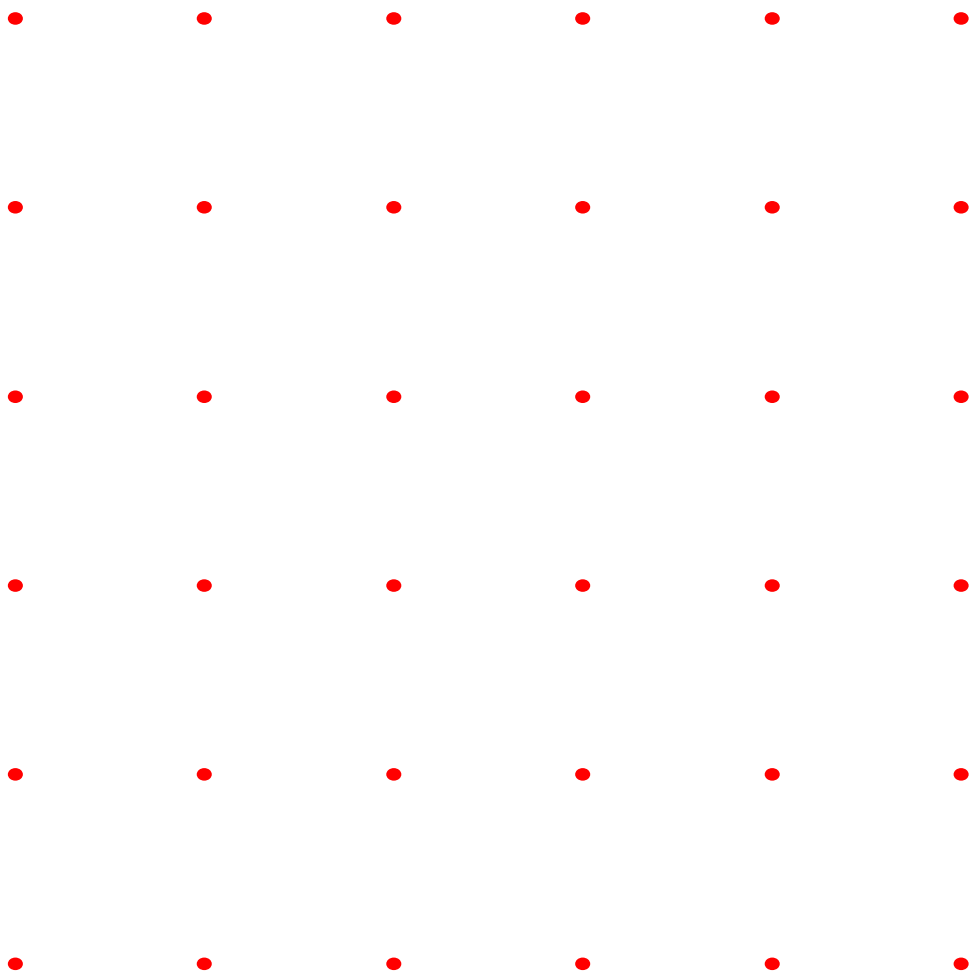

Place le maximum de « pions » sur les points du réseau de façon que quatre d'entre eux ne soient jamais les sommets d'un rectangle. Quel est ton record ?

Les pions utilisés peuvent être des écrous ou des graines…

19 -

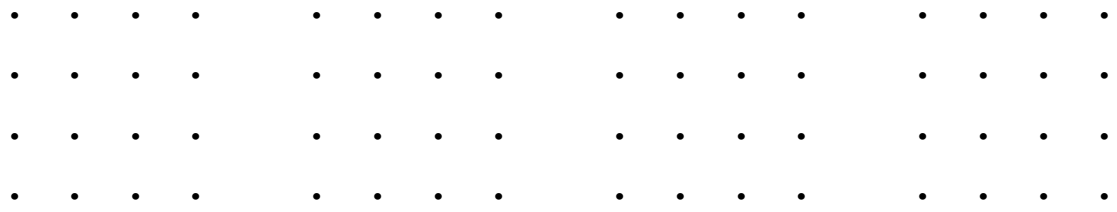

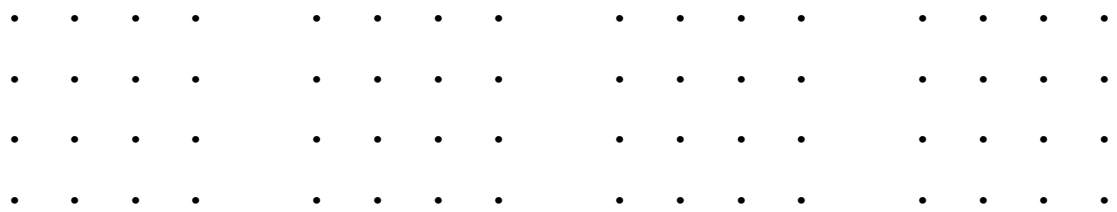

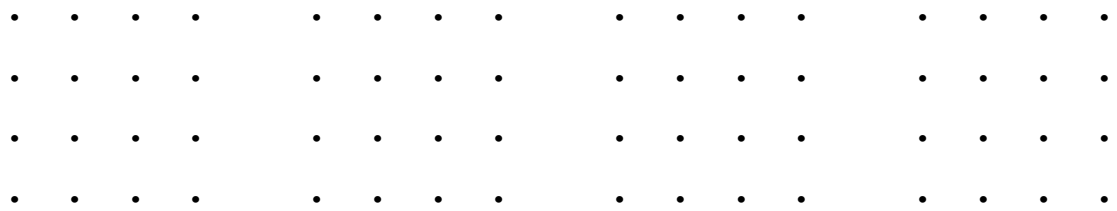

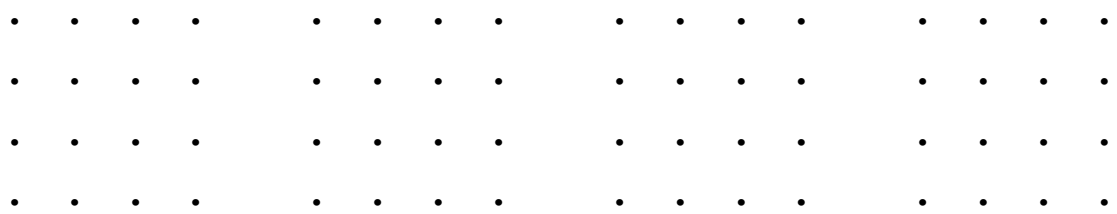

Jeu de Hip

Grilles 4×4 pour un jeu « papier crayon »

19 -

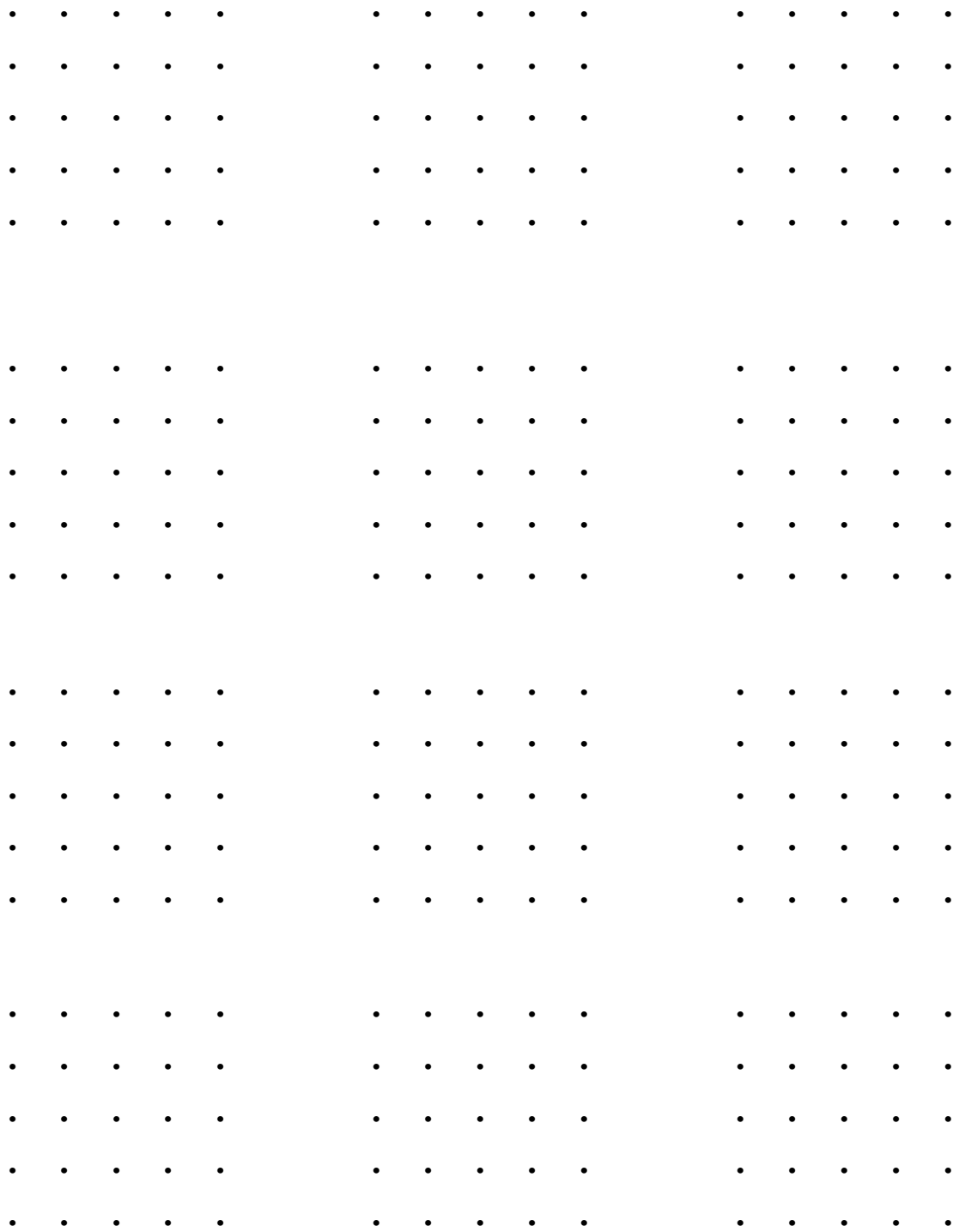

Jeu de Hip

Grilles 5×5 pour un jeu « papier crayon »

19 -

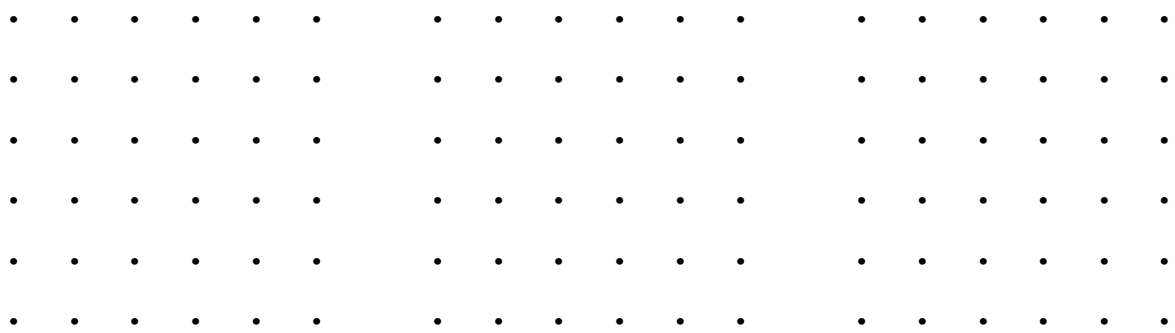

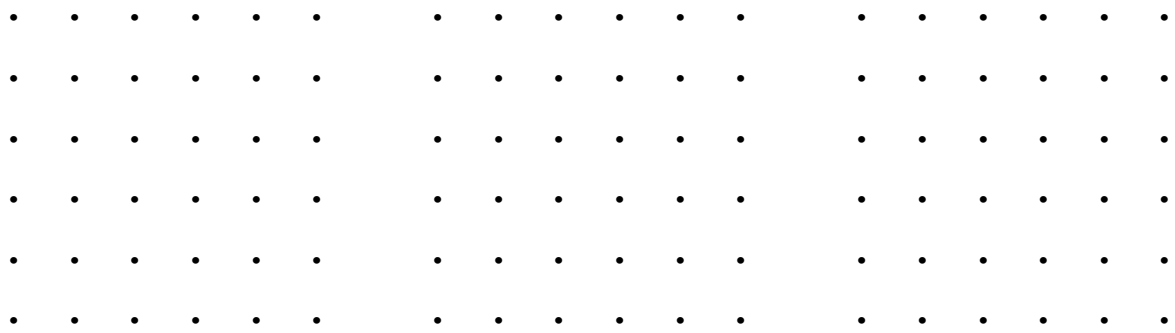

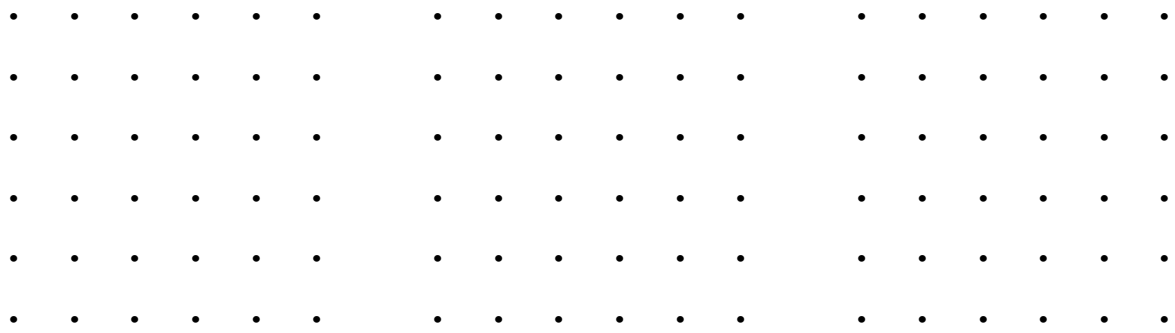

Jeu de Hip

Grilles 6×6 pour un jeu « papier crayon »

19 -

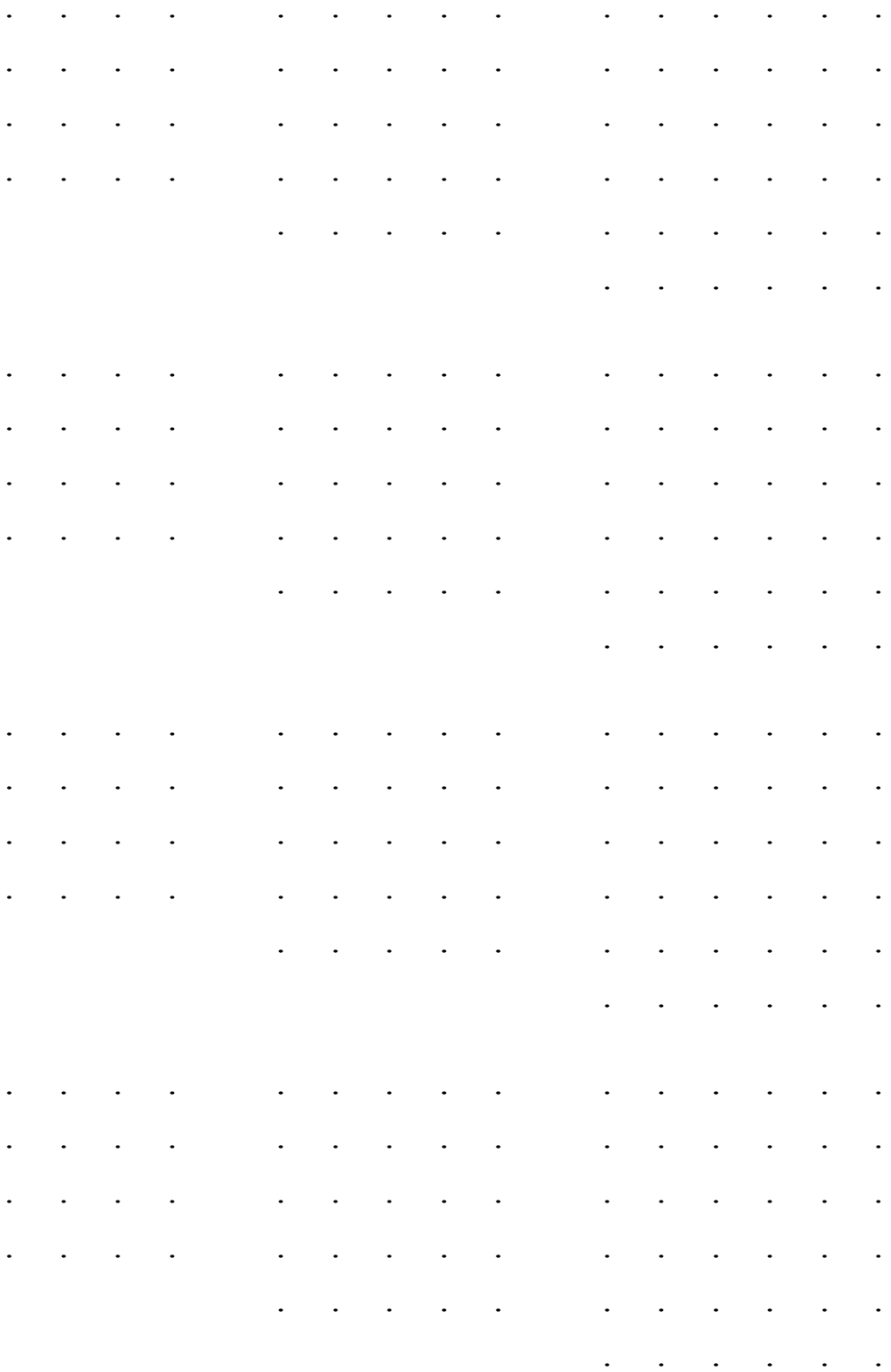

Jeu de HIP : des grilles progressives